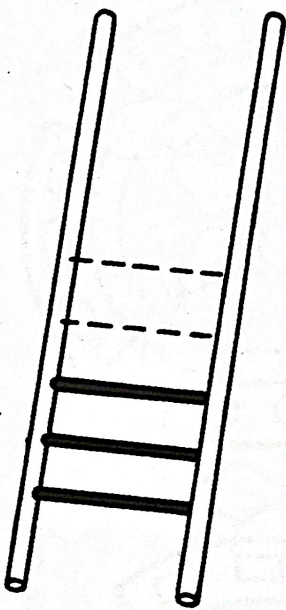



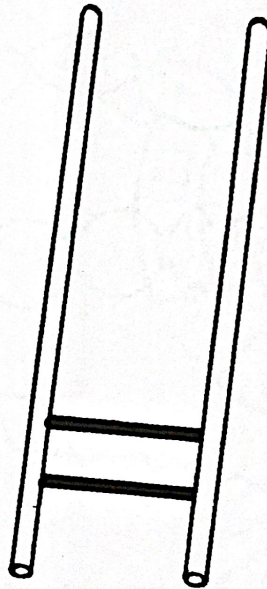
Pabeidz zīmējumu:  
katrās trepēs jābūt tik pakāpieniem, cik norādīts!




5




8




7



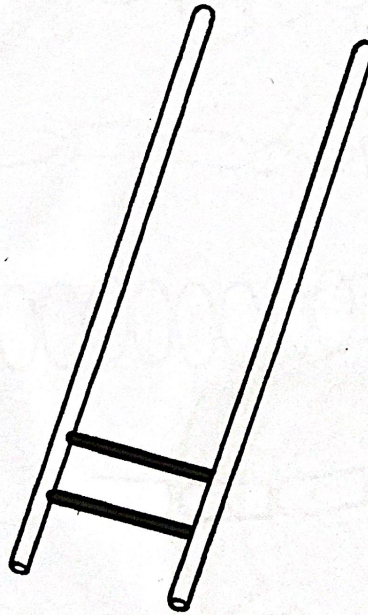
9




6



3




8

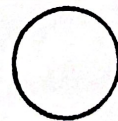











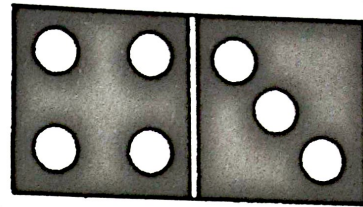


4


Pieraksti, cik punktu uz katra kauliņa !




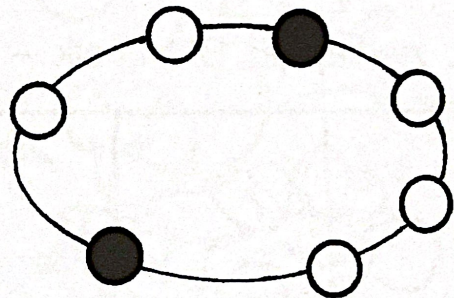
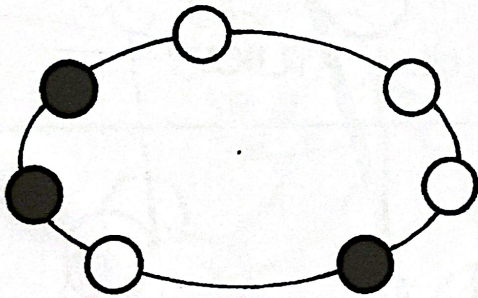
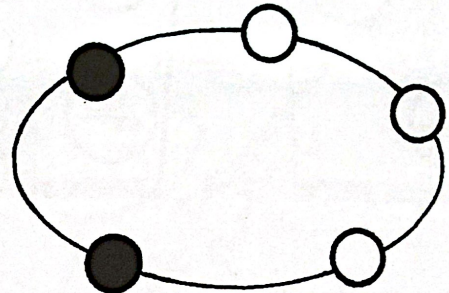
5




Ieraksti, cik MELNO bumbiņu, cik BALTO bumbiņu! Cik bumbiņu PAVISAM ? Pabeidz zīmējumu !



2 4




3



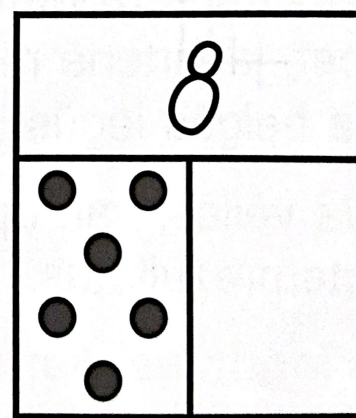

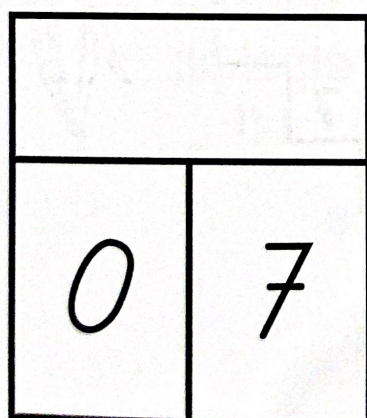
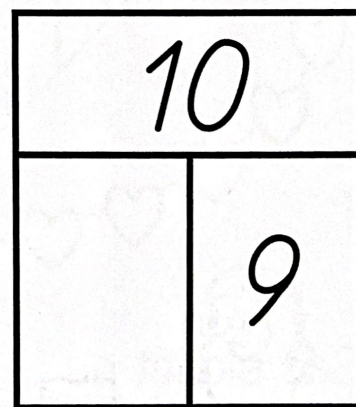





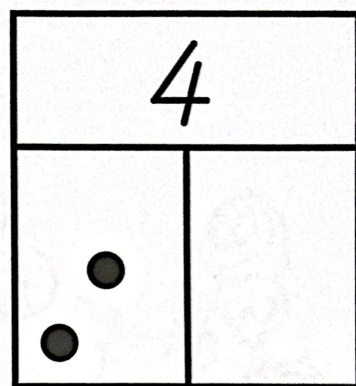


5

Kas paslēpies katrā attēlā?  
 To uzzināsi, ja savienosi punktus pēc kārtas.





Nosauc skaitļus PĒC KĀRTAS un uzraksti!

Ieraksti tukšajā lodziņā, cik kopā vai cik trūkst?



Pabeidz zīmējumu un izkrāso!



Uzzīmē savu taurenīti!

